Chapter **01**

Numbers

1. 222 is ..... 199.

Which words should fill the blank?

(a) greater than (b) less than (c) equal to (d) either (a) or (c)

2. Fill in the blanks :

1. 10 greater than largest 2 digit number is A.
2. 76 tens = ... B .....
3. Four hundred and thirty six is same as ..... C .....

	A	B	C
(a)	119	7610	463
(b)	109	760	436
(c)	119	7160	436
(d)	109	760	432

3. 7 tens and 3 ones is ☐ 73.

Which words fill the blank?

(a) greater than (b) equal to (c) less than (d) None of these

4. What is the greatest 3-digit number that can be formed from 6 7 2 ?

(a) 672 (b) 762 (c) 267 (d) 726

5.

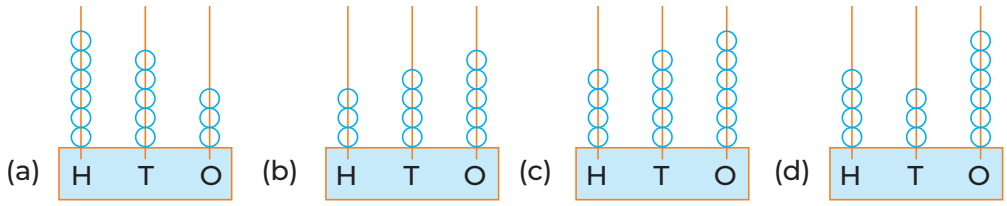

Which of the following abacus shows 436?

Directions (Q. Nos. 6-8) *Look at the numbers given and answer following questions:*

8	0	6	5

6. What is the greatest 3-digit odd number that can be formed?

(a) 860 (b) 806
(c) 608 (d) 865

7. What number has the gratest value in the hundreds place?

(a) 694 (b) 815
(c) 983 (d) 672

8. What is the place value of 7 in the 875?

(a) 7 (b) 700
(c) 1 (d) 70

9. Read the following clue and tell what is the number?

My 10's digit is 2
100's digit is 4
and one's digit is 5

(a) 245 (b) 452
(c) 425 (d) 524

10. Find the missing number in the following?

$$257 = 200 + \square \times 10 + 7$$

(a) 257 (b) 50
(c) 5 (d) 20

11. Which of the following statements is true about the numbers in the box?

16	32	48	50	62	94

(a) They are all greater than 80
(b) They are all less than 90
(c) They are all between 15 to 95
(d) They are greater than 94

12. What number replaces the question mark in the following?

Before	Number	After
49	?	51

(a) 52 (b) 48
(c) 90 (d) 50

13. What number is one more than 900?

(a) 1000 (b) 901
(c) 899 (d) 500

14. Identify the correct descending order.

(a) 65, 56, 45, 54, 64, 46 (b) 65, 64, 56, 54, 45, 46
(c) 65, 64, 56, 54, 46, 45 (d) 65, 56, 54, 64, 46, 45

15.

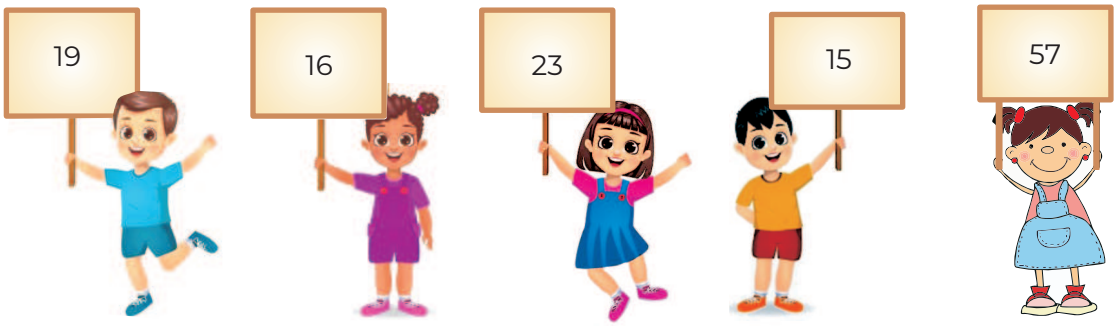

Who is holding an object with an even number on it?

Sourav Pranvi Olivia Nitin Mahi

(a) Sourav (b) Nitin
(c) Mahi (d) Pranvi

Answers

1.	(a)	**2.**	(b)	**3.**	(b)	**4.**	(b)	**5.**	(d)	**6.**	(d)	**7.**	(c)	**8.**	(d)	**9.**	(c)	**10.**	(c)
11.	(c)	**12.**	(d)	**13.**	(b)	**14.**	(c)	**15.**	(d)										